Name:

GCSE Maths 2022
Edexcel Higher Paper 3
Set A
Calculator

Corbettmaths

Equipment

1. A black ink ball-point pen.
2. A pencil.
3. An eraser.
4. A ruler.
5. A pair of compasses.
6. A protractor.

Guidance

1. Read each question carefully.
2. Check your answers seem right.
3. Always show your workings

Information

1. This paper has been created based on topics in the Advance Information.
2. Also see Corbettmaths for the checklist for the entire GCSE as these topics may still be useful for Paper 3
3. There is one question per topic - this paper is designed to give an opportunity to practice each topic rather than replicate the actual paper.
4. The marks for questions are shown in brackets

GCSE 2022 Resources

© CORBETTMATHS 2022

1. (a) $y^4 \times y^n = 1$

Work out the value of n

……..

(1)

(b) Simplify fully $\dfrac{a^8}{a^3 \times a^{-9}}$

……..

(2)

---

2. Harriet travelled from Bath to Cardiff.
Her average speed was 58 miles per hour.

There is traffic on the return journey.
Her average speed is reduced by 23%

Work out the average speed on the return journey.

.....mph

(3)

© CORBETTMATHS 2022

3. Susan buys an antique for £120 and sells it for £216.

Work out her percentage profit

.....%

(3)

---

4. Natalie invests £600 for 5 years at 3% per year compound interest.
How much interest does she earn?

£.....

(2)

---

5. Lauren is given a 12% pay rise.
Her new salary is £24,080

What was Lauren's salary before the pay rise?

£.....

(3)

© CORBETTMATHS 2022

6. Write $2.1\dot{6}\dot{5}$ as a mixed number.
Give your answer in its simplest form.

.....
(3)

---

7. Jim is making green paint by mixing blue paint and yellow paint in the ratio 8:3

(a) Write the ratio of blue paint to yellow paint in the form 1:n

……
(1)

Jim has 120 litres of blue paint and 31.5 litres of yellow paint.

(b) What is the maximum amount of green paint he can make?

……litres
(3)

© CORBETTMATHS 2022

8. The table shows a set of values for x and y.
y is directly proportional the the square root of x.

x	25	
y	9	36

Complete the table

(3)

---

9. It takes 6 hours for 20 workers to seed 40 acres.

How long would it take 15 people to seed 25 acres?

.....

(2)

© CORBETTMATHS 2022

10. Anthony measured the length and width of a rectangle.
He measured the length to be 38cm correct to the nearest centimetre.
He measured the width to be 30cm correct to the nearest 10 centimetres.

Calculate the lower bound for the area of this rectangle.

.....cm²
(2)

---

11. Jim picks a five digit odd number.
The second digit is less than 5.
The fourth digit is a positive cube number
The first digit is a prime number.

How many different numbers could he pick?

.....
(3)

© CORBETTMATHS 2022

12. Ballymena Rovers started a football season on –14 points

Each win is worth 5 points.
Each draw is worth 1 point
Each loss is worth –2 points.

Over the season, Ballymena Rovers won 15 matches, drew 3 matches & lost 7.

How many points did they finish with at the end of the season?

.....
(2)

---

13. Expand and simplify $y(3y - 1) + (y + 4)(1 - y)$

.....
(2)

---

14. Expand and simplify $(x - 7)^2$

.....
(2)

© CORBETTMATHS 2022

15. Factorise $81 - 4y^2$

.....

(2)

---

16. Simplify fully

$$\frac{x^3 - x}{x + 2} \div \frac{x^2 - x}{x^2 - 5x - 14}$$

.....

(3)

---

17. Given that a = 4, b = 9 and c = –5

Work out the value of

$$\frac{ab + 24}{2c}$$

.....

(3)

© CORBETTMATHS 2022

18.

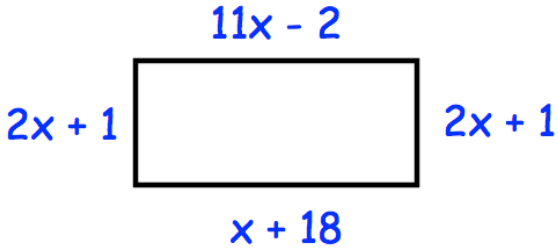

Shown below is a rectangle.
The expressions for the lengths and widths are in centimetres.

Find the perimeter of the rectangle.

.....
(4)

---

19. Make w the subject of the formula

$$g = \frac{w}{w - 5}$$

w = ...
(3)

© CORBETTMATHS 2022

20.

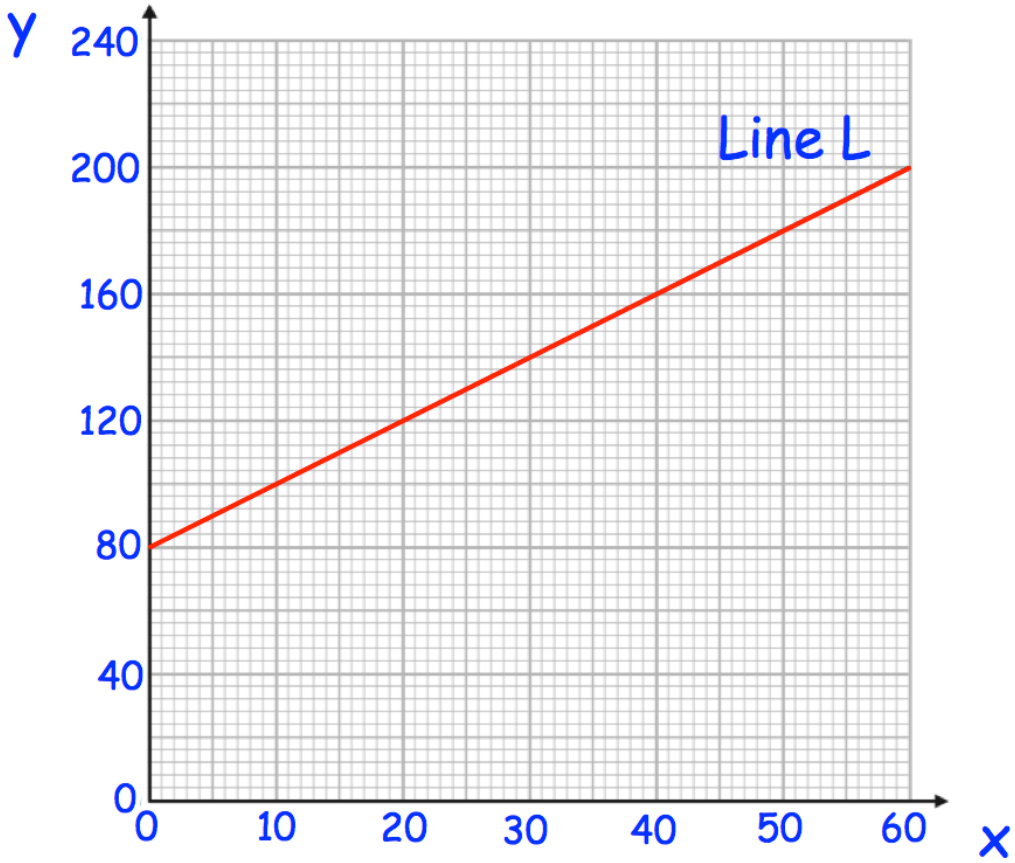

(a) Work out the gradient of Line L.

.....
(2)

(b) Work out the equation of Line L.

.....
(2)

© CORBETTMATHS 2022

21. Solve the simultaneous equations

$$x^2 + y^2 = 25$$
$$x + y = 7$$

.....

(5)

© CORBETTMATHS 2022

22. (a) Show that the equation $20 - x^3 - 7x^2 = 0$ can be rearranged to give

$$x = \frac{20}{x^2} - 7$$

(2)

(b) Using $x_{n+1} = \frac{20}{x_n^2} - 7$ with $x_0 = -9$

find the values of x_1 , x_2 and x_3

x_1 = ……..

x_2 = ……..

x_3 = ……..

(3)

(c) Explain what the values of x_1 , x_2 and x_3 represent

……

……

(2)

© CORBETTMATHS 2022

23. The lengths of 200 fish in a pond, l centimetres, are recorded below.

Length, l	Frequency
$0 < l \leq 4$	36
$4 < l \leq 6$	40
$6 < l \leq 8$	48
$8 < l \leq 12$	44
$12 < l \leq 20$	32

(a)

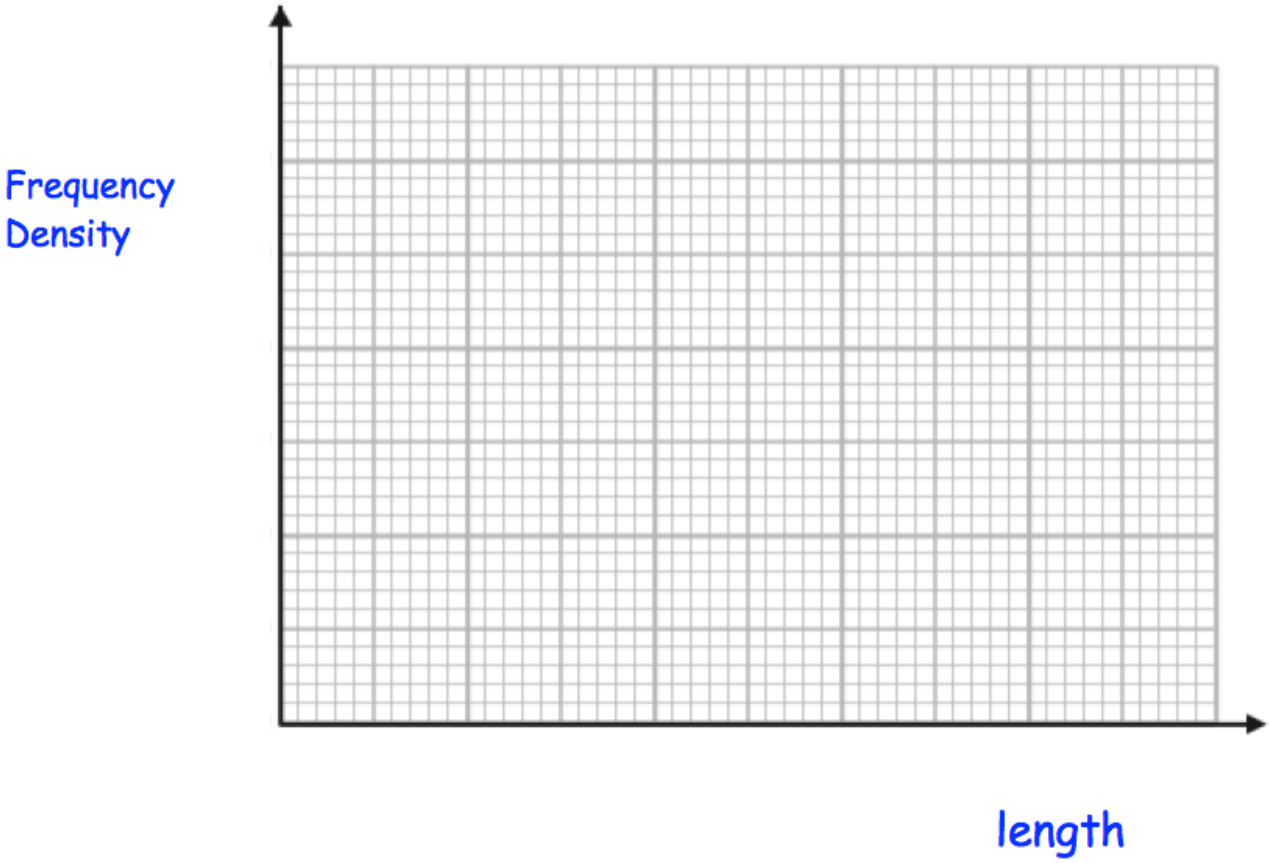

Draw a histogram for this data.

(3)

(b) Work out an estimate for the fraction of the fish that have a length between 5cm and 11cm.

.....

(2)

© CORBETTMATHS 2022

24. The table shows the distance travelled to school by 47 students.

Distance (miles)	Frequency
$0 < d \leq 2$	19
$2 < d \leq 4$	10
$4 < d \leq 6$	11
$6 < d \leq 8$	4
$8 < d \leq 10$	3

(a) Draw a frequency polygon to represent this data.

(2)

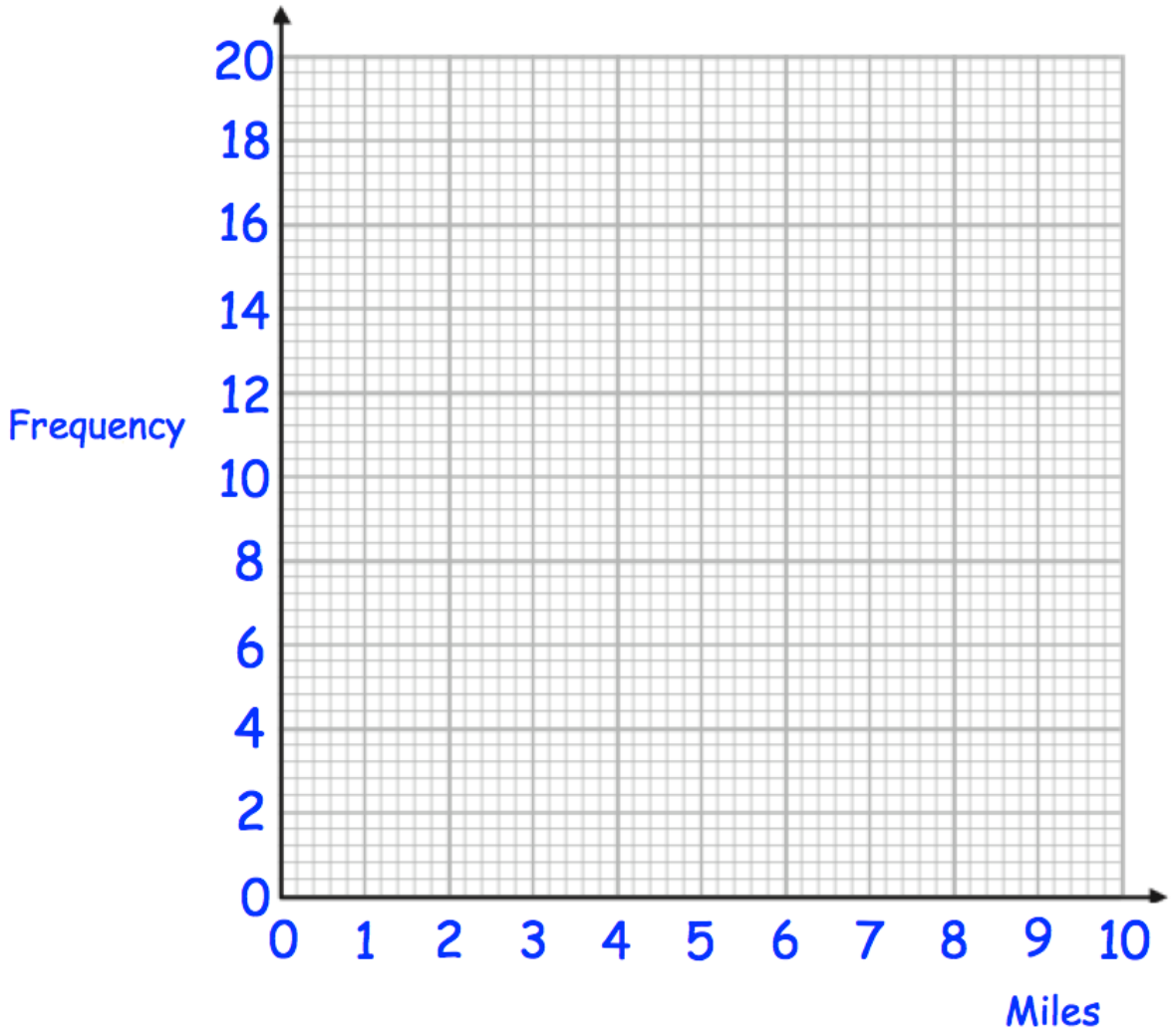

One student is chosen at random.

(b) Work out the probability that this student travels more than 6 miles to school.

.....

(1)

© CORBETTMATHS 2022

25. George has a bag of marbles.
There are 6 red and 4 white marbles.

George takes out a marble at random and records its colour.
Without replacement, George takes out another marble, at random.

(a)

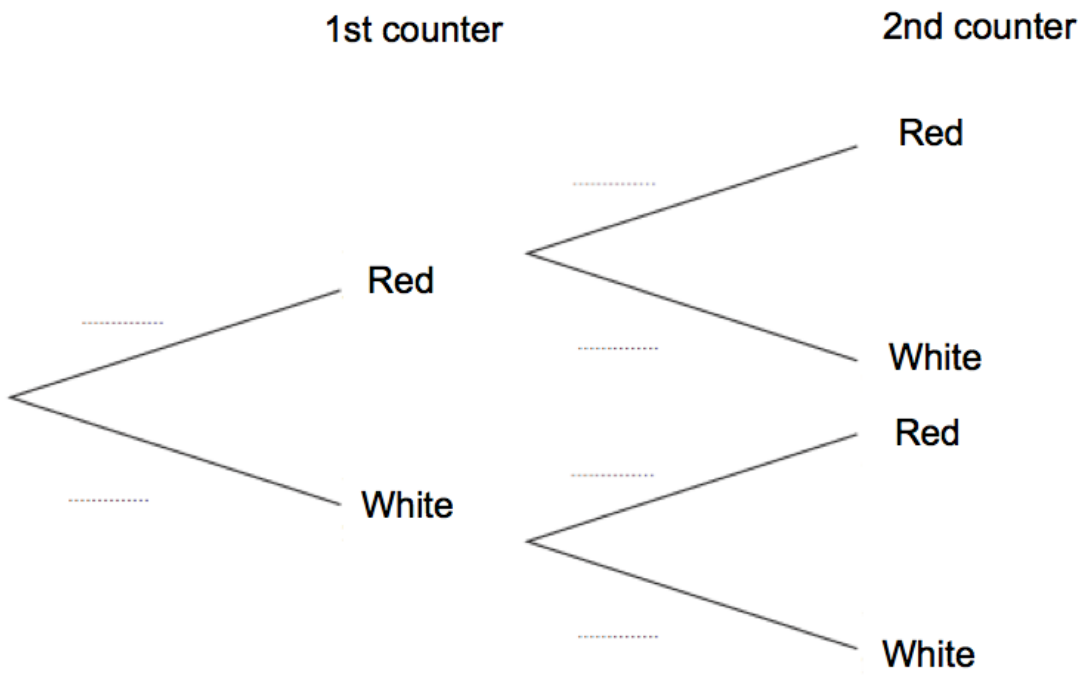

Complete the probability tree diagram.

(2)

(b) Find the probability that the two marbles are the same colour.

.....
(3)

© CORBETTMATHS 2022

26.

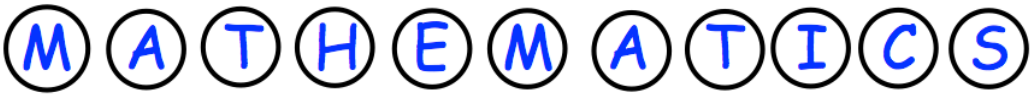

A bag contains discs, each with a letter written on it.

One disc is taken at random from the bag.
The disc is not replaced.
Another disc is taken at random from the bag.

Calculate the probability that exactly one M is taken from the bag.

.....
(5)

© CORBETTMATHS 2022

27.

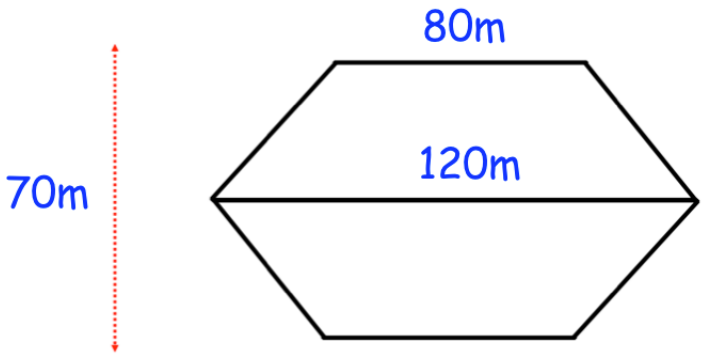

A farmer owns two identical fields.
Each field is a trapezium

The farmer is going to plant a crop.

Each 8 kilogram bag of seed costs £19.99
60g of seed covers an area of 1m²

The farmer has £1000 to spend on seed.

Has the farmer got enough money to buy all the seed he needs to cover both fields?

(5)

© CORBETTMATHS 2022

28.

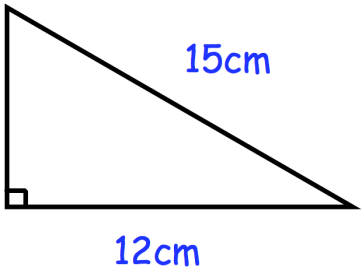

Shown is a right-angled triangle.

Work out the area of the triangle

.....
(4)

29.

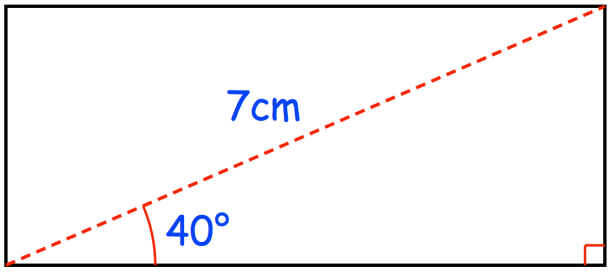

Work out the area of the rectangle

.....cm²
(4)

© CORBETTMATHS 2022

30.

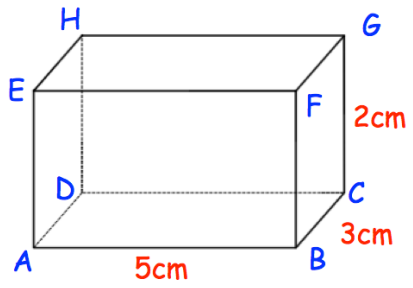

Shown below is a cuboid

Calculate the size of angle ACE.

.....

(4)

---

31. The flight from Perth to London is 16 hours and 35 minutes.
The time is Perth is 7 hours ahead of London.
A flight leaves Perth at 8am on Wednesday.
What is the time in London when the flight arrives?

.....

(3)

© CORBETTMATHS 2022

32.

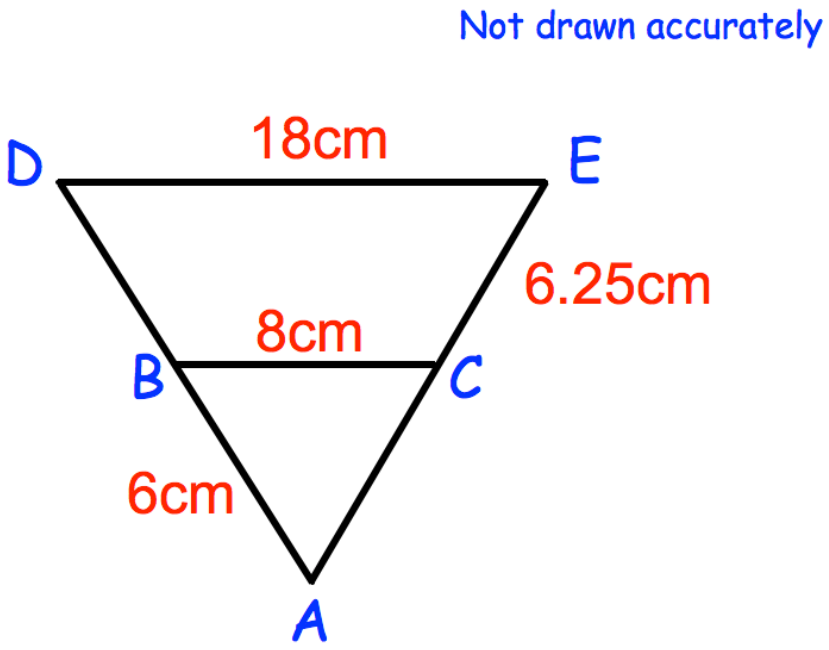

Triangle *ABC* is similar to triangle *ADE.*

AB = 6cm
BC = 8cm
CE = 6.25cm
DE = 18cm

(a) Work out the length of DB.

.....cm
(2)

(b) Work out the length of AC.

.....cm
(2)

© CORBETTMATHS 2022

33.

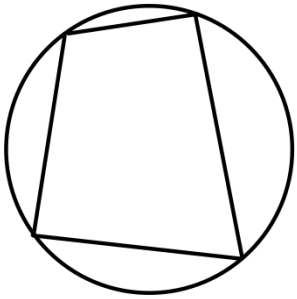

Prove the opposite angles in a cyclic quadrilateral add to 180°

(3)

---

34. **c** = $\begin{pmatrix} -2 \\ q \end{pmatrix}$ **d** = $\begin{pmatrix} p \\ 3 \end{pmatrix}$

Given 6**d** – **c** = $\begin{pmatrix} 26 \\ 22 \end{pmatrix}$

Work out the values of p and q.

p = …….. q = ...

(2)

© CORBETTMATHS 2022

35. Miss Black completes a journey in 3 stages.
In stage 1, she drives at a speed of 40km/h for 45 minutes.
In stage 2, she drives at 60 km/h for 2 hours 9 minutes.
Altogether, over the 3 stages, Miss Black drives 171.6km in 3 hours 15 minutes

What is her average speed, in km/h, in stage 3?

……..km/h
(4)

© CORBETTMATHS 2022